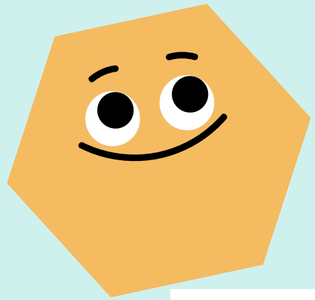
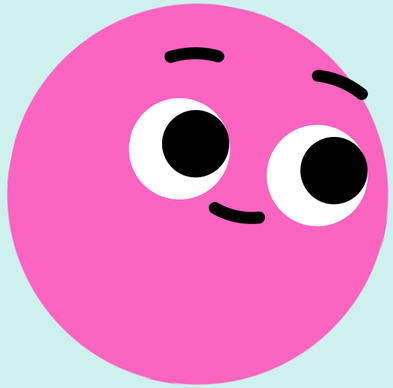
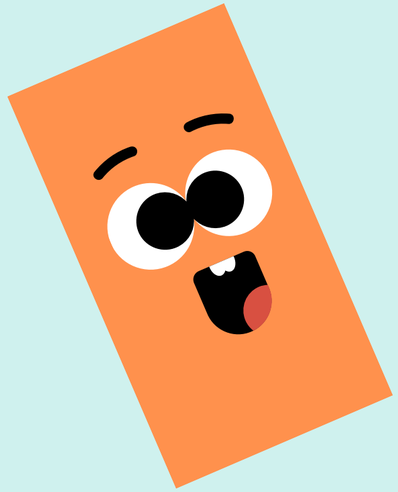
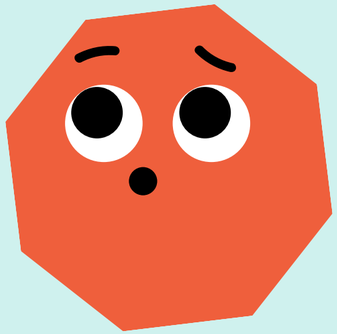

Geometrinės figūros

PARENGĖ: MOKYTOJA ANA MOCKŪNIENĖ

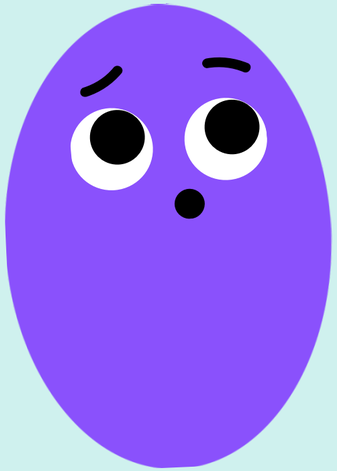
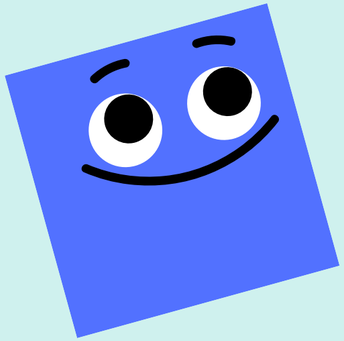
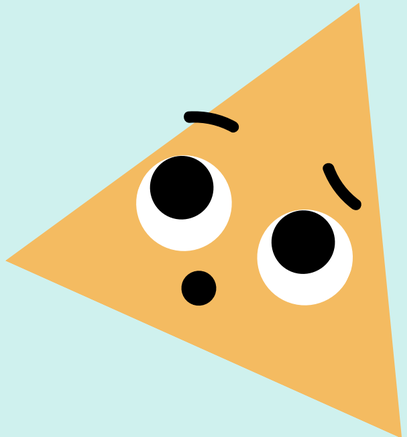

Uždaviniai:

1. Atpažinti ir įvardyti pagrindines geometrines figūras (trikampį, kvadratą, apskritimą ir kt.),
2. Suprasti geometrinių figūrų savybes ir taikymą realiame gyvenime, pvz. architektūroje.
3. Mokytis kūrybiškai pritaikyti geometrines figūras tiek matematikos, tiek dailės kontekste, dirbant grupėse ir individualiai, atliekant praktines užduotis.

Kokias geometrines figūras matote?

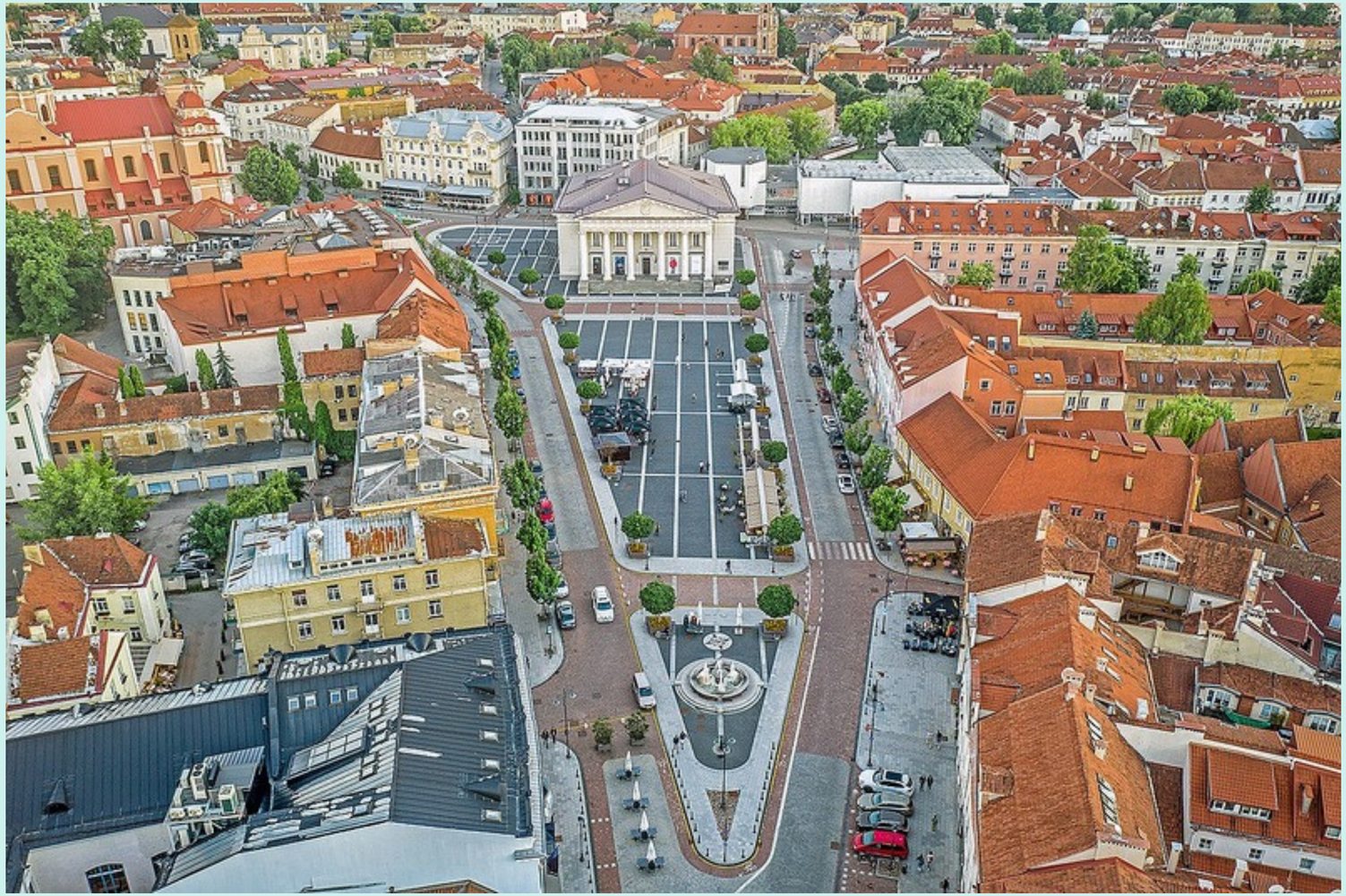

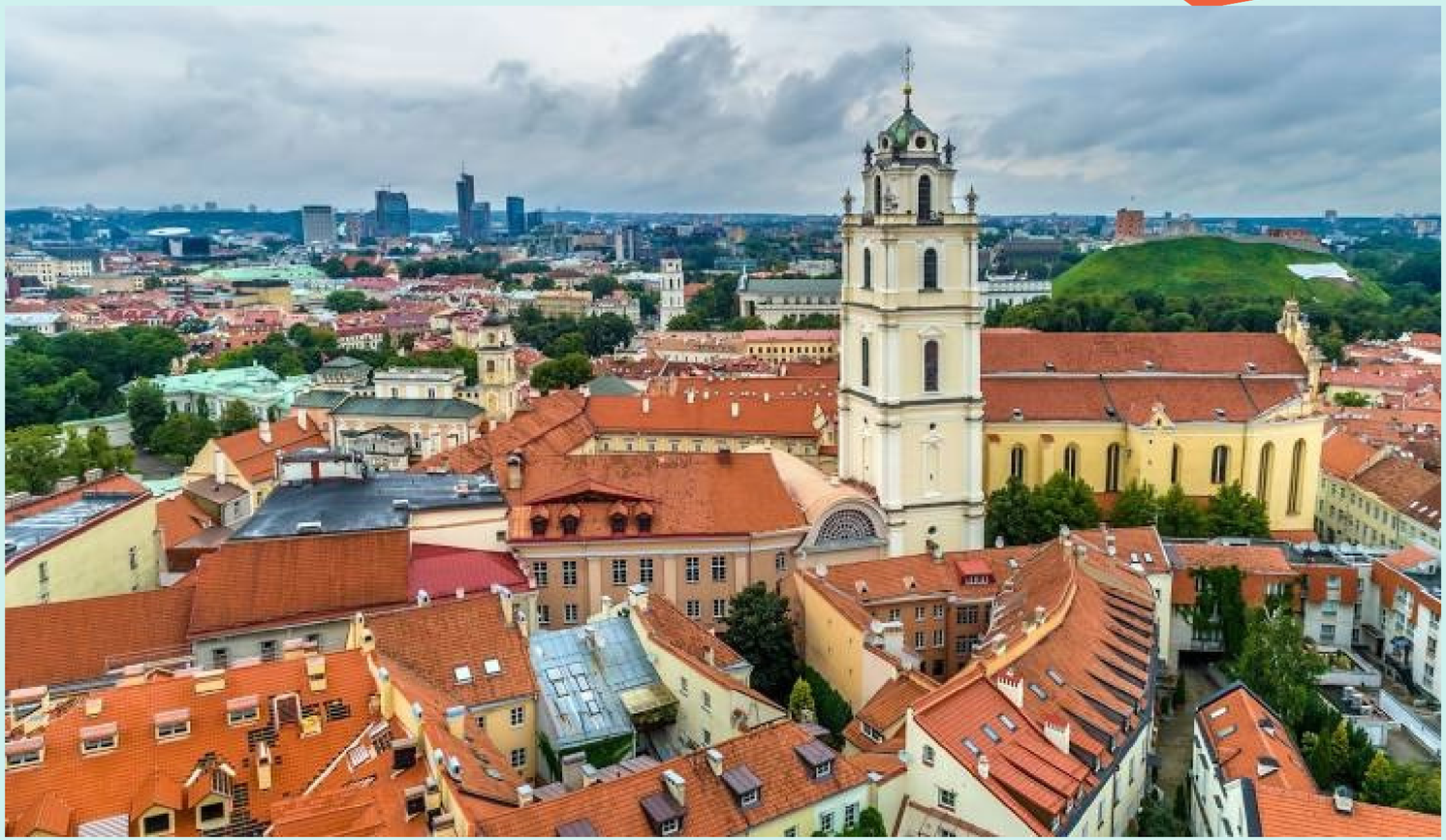

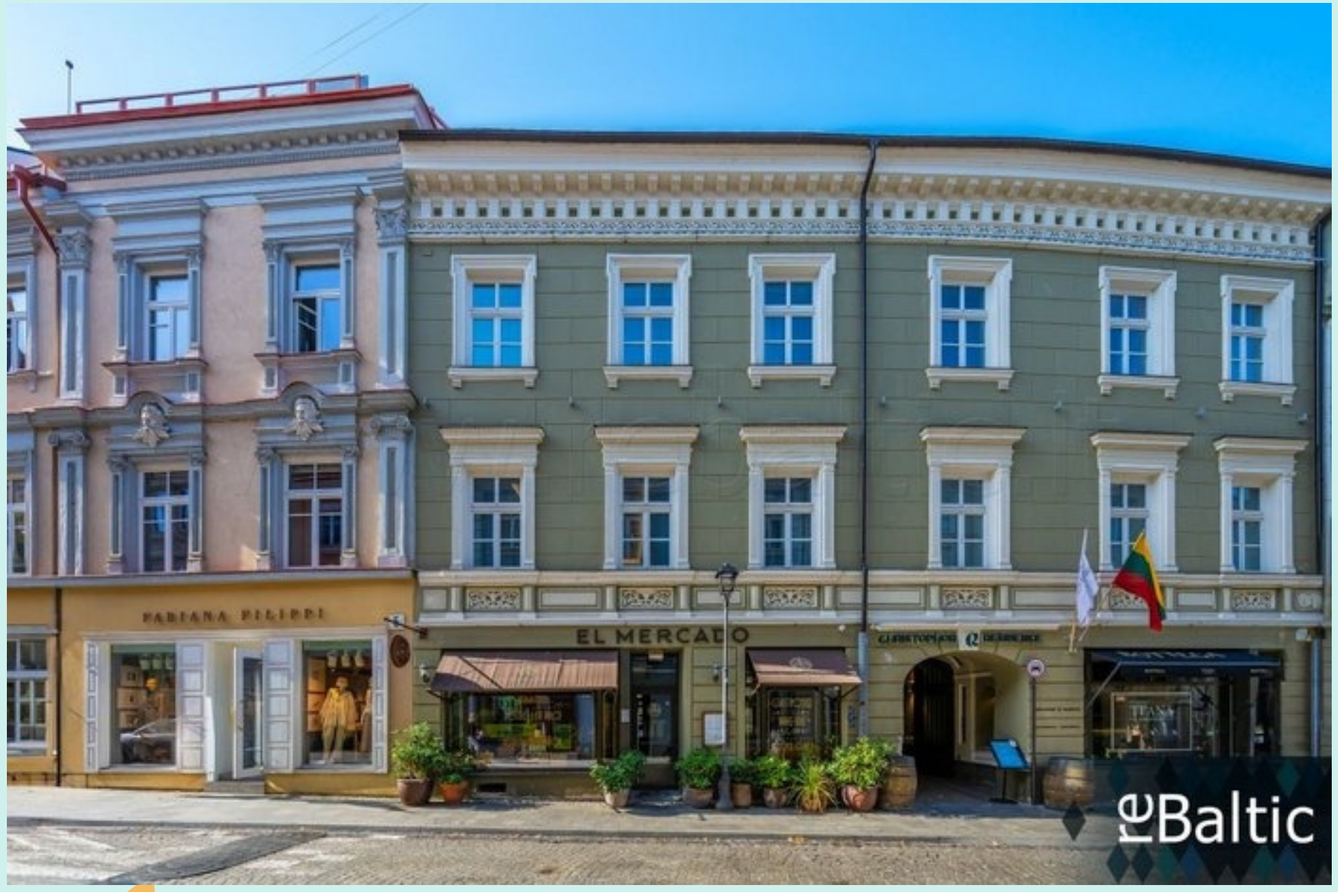
FABIANA FILIPPI
EL MERCADO
reBaltic

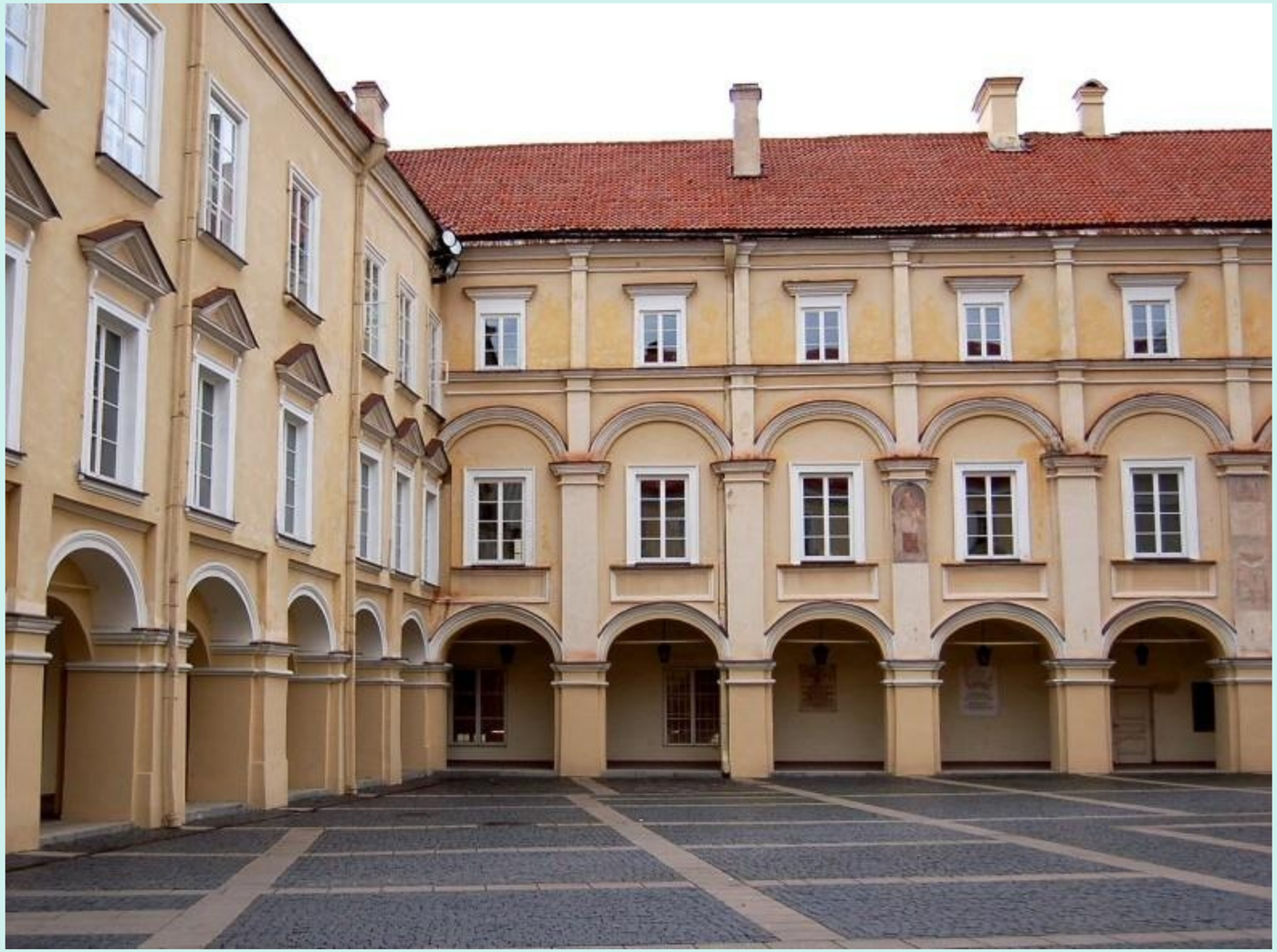

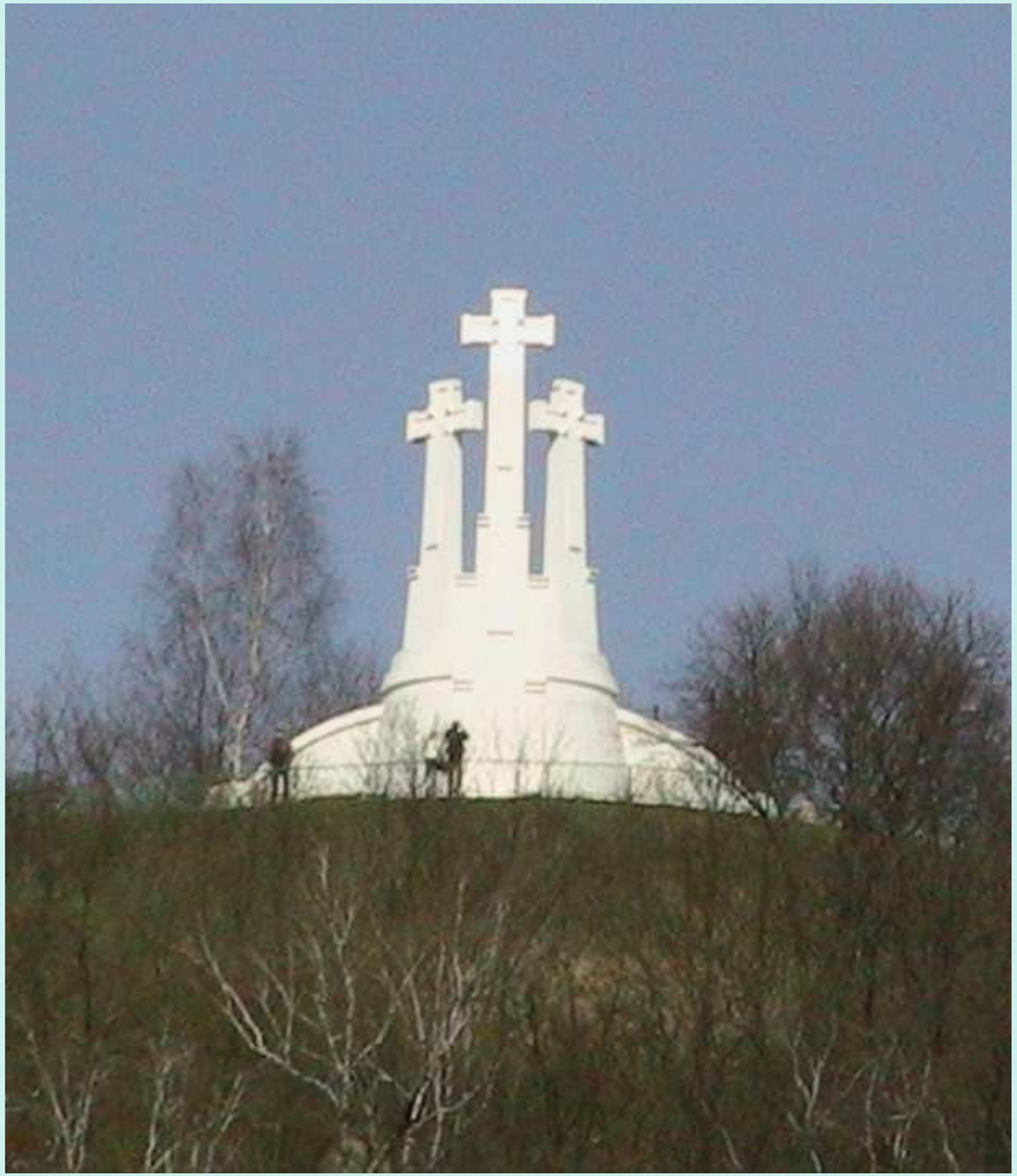

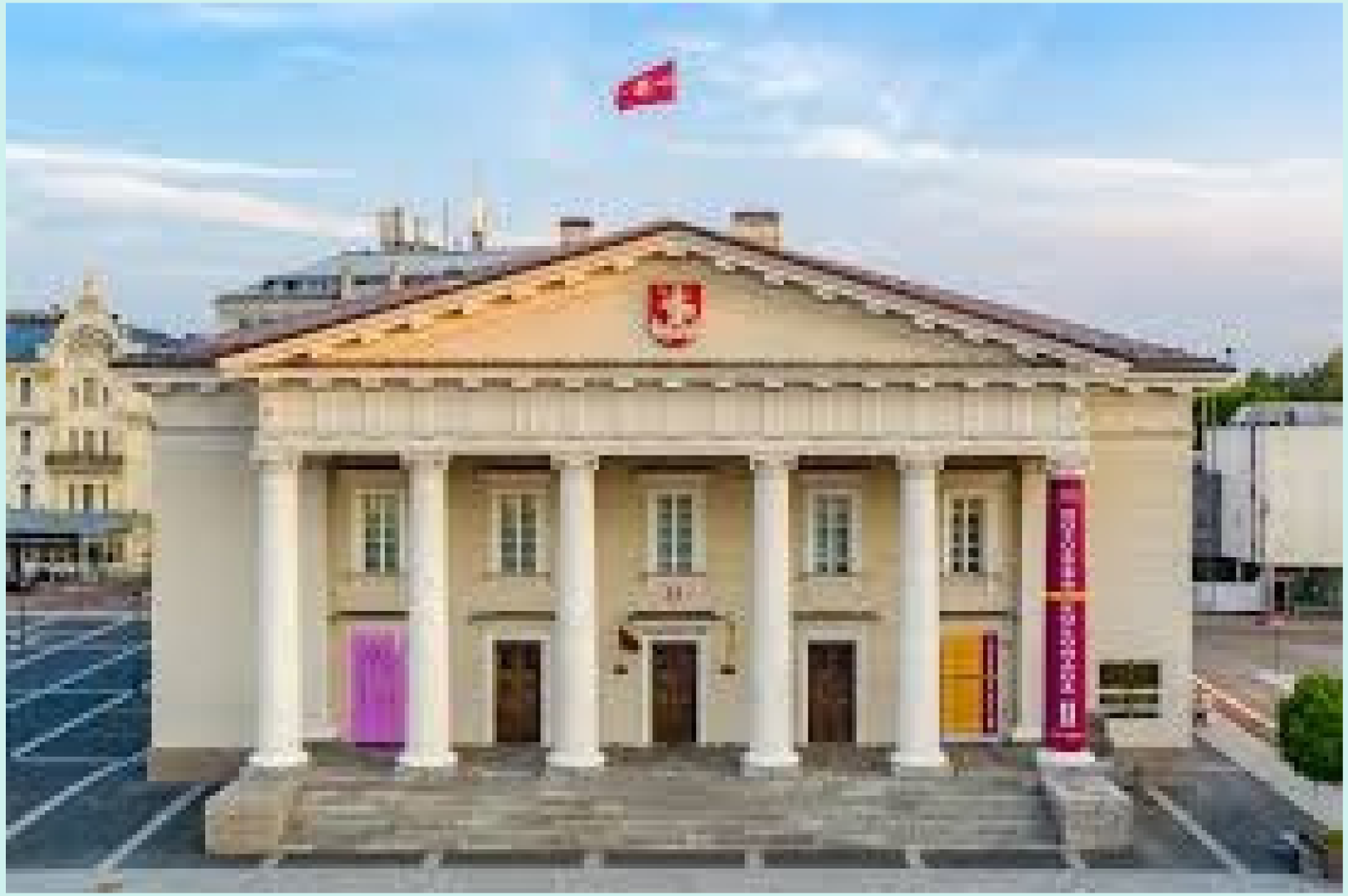

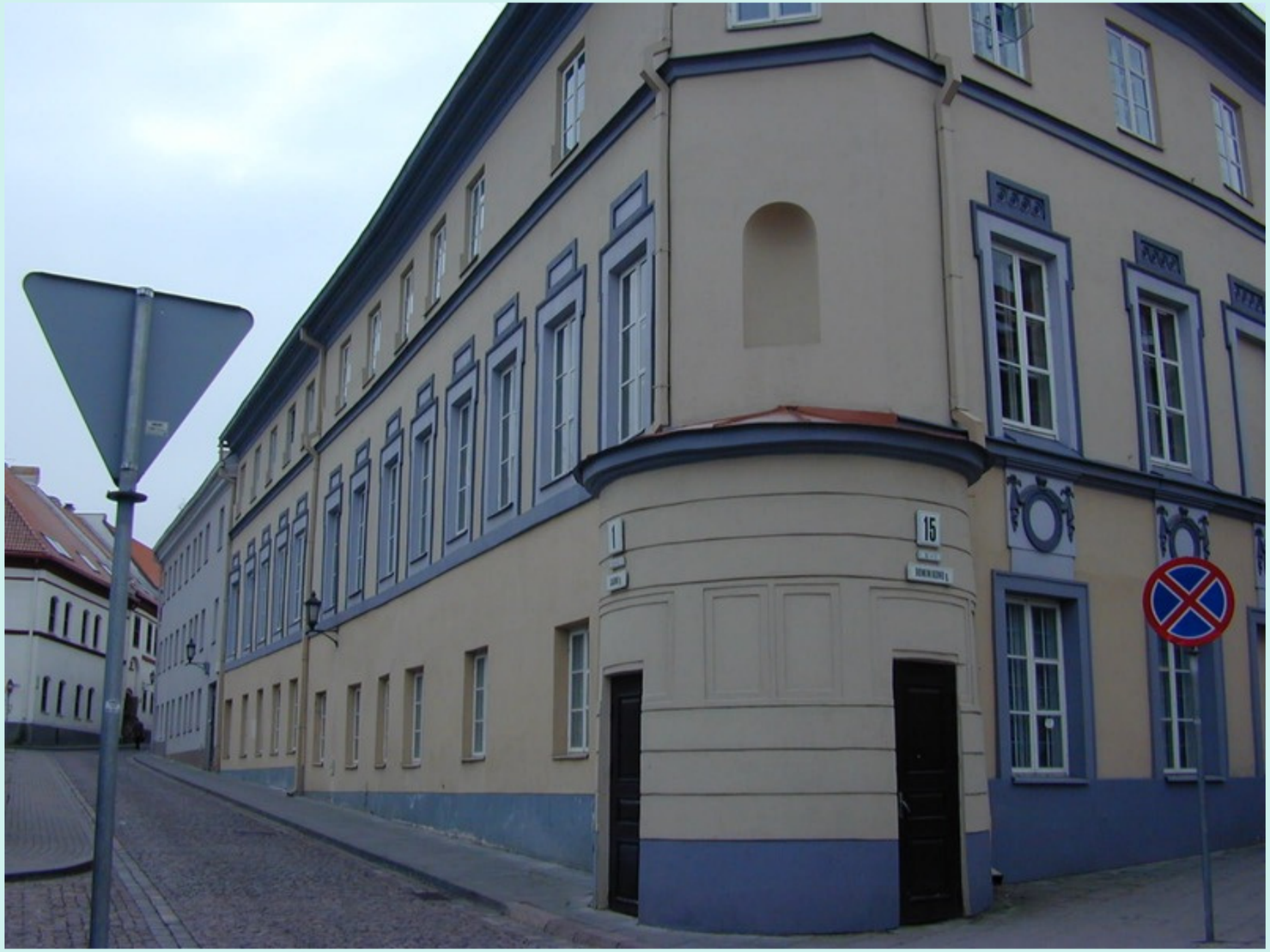
15

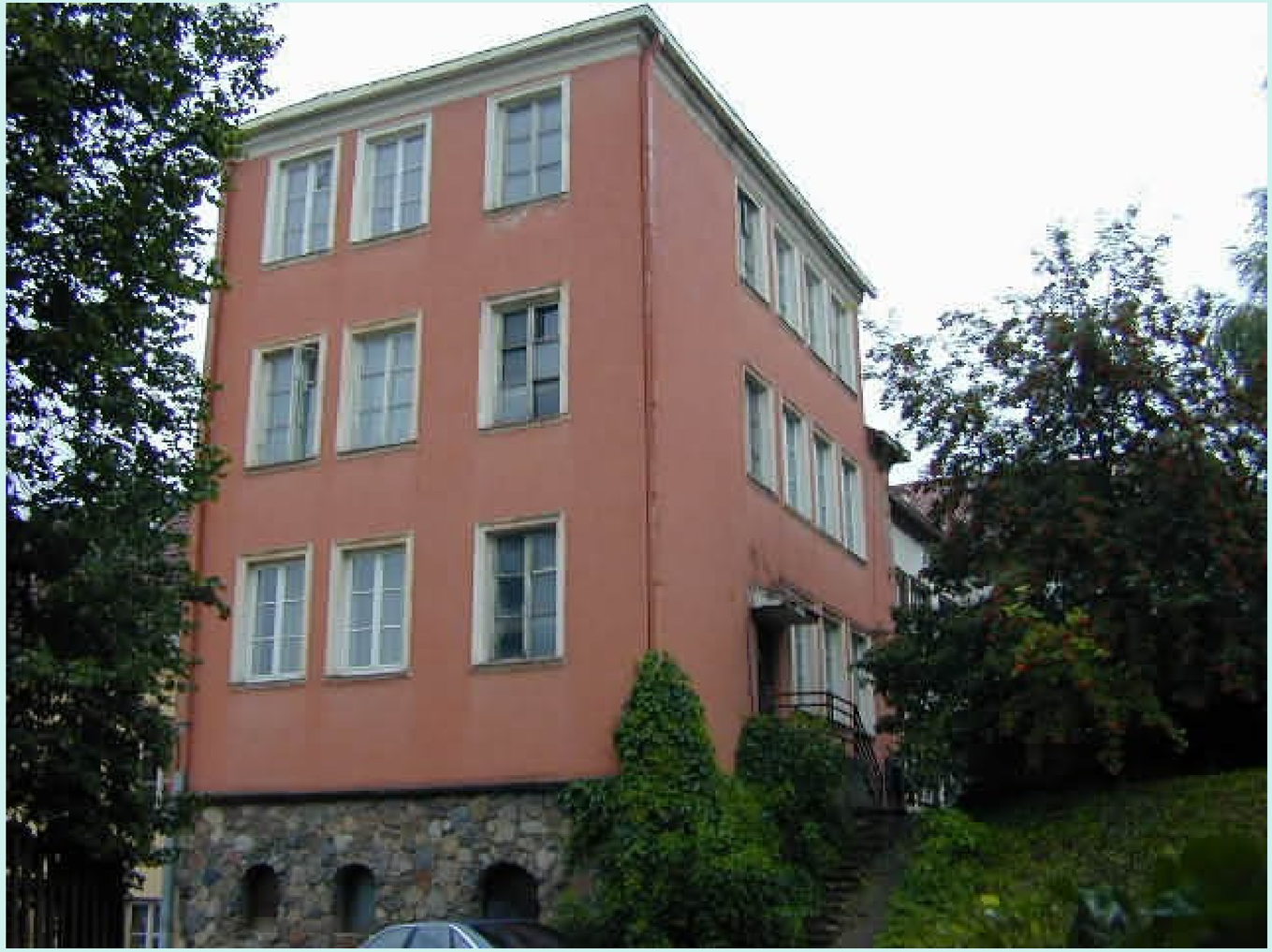

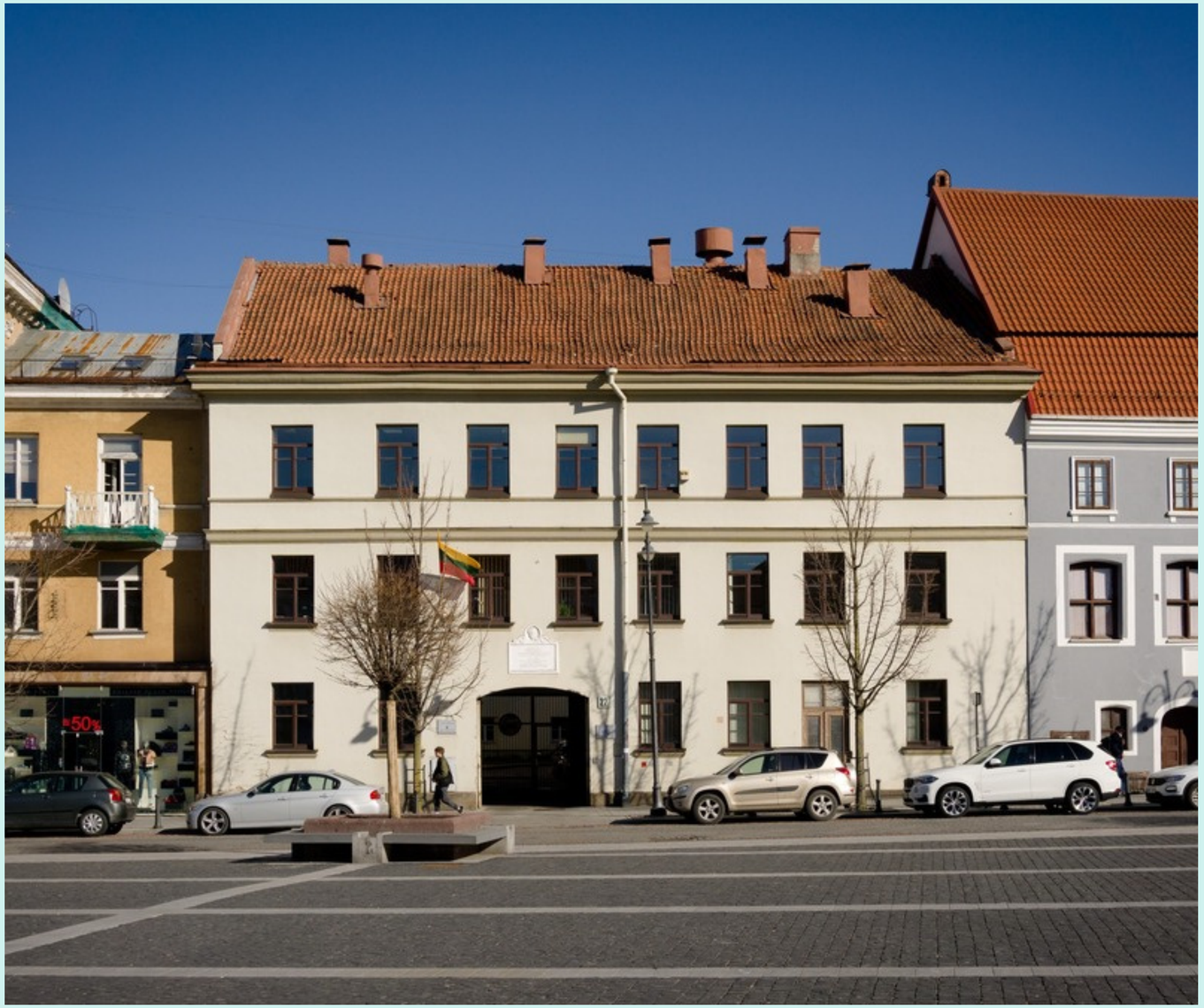
50%

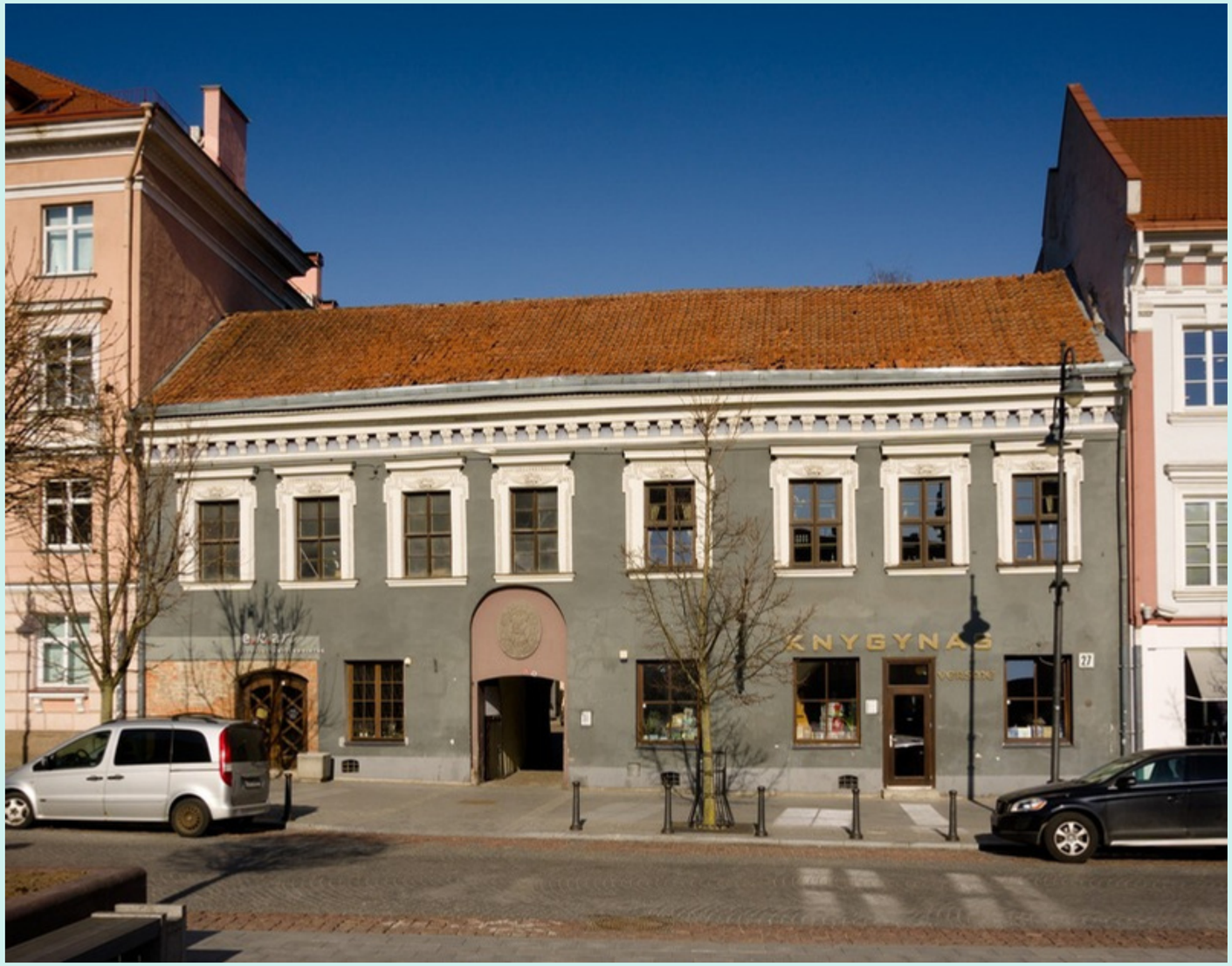
KNYGYNAS

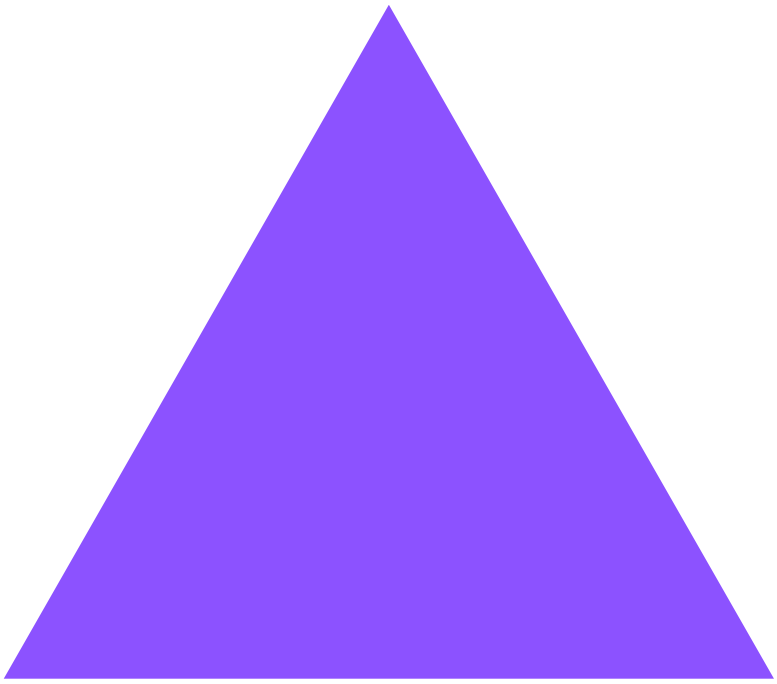
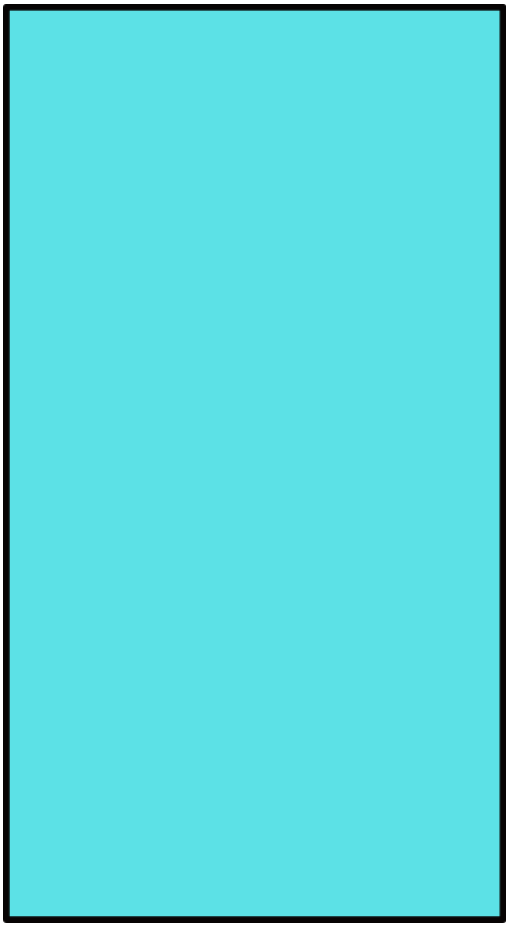

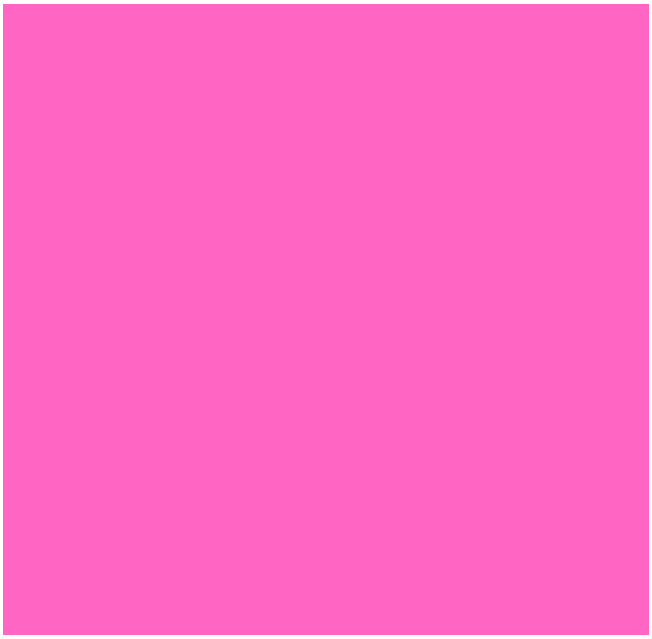

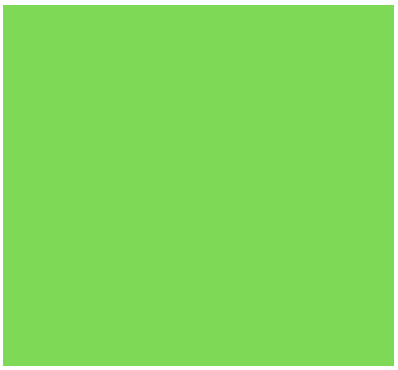
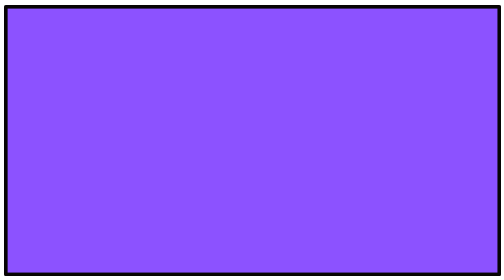
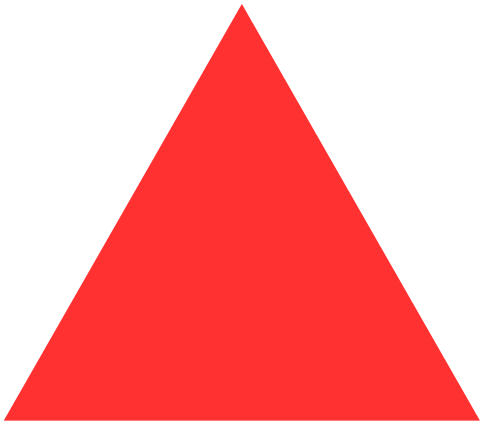
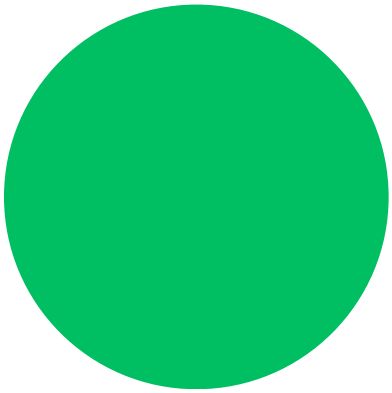
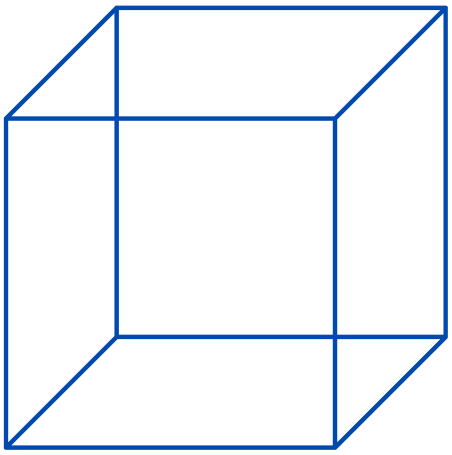
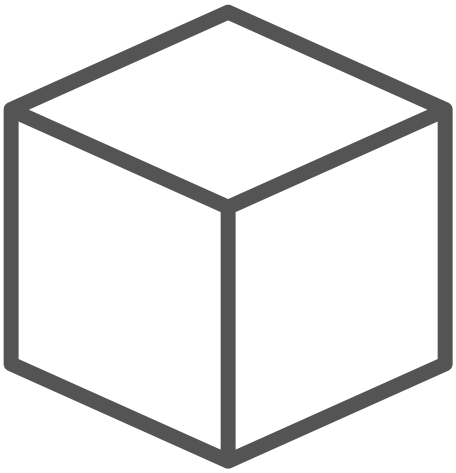
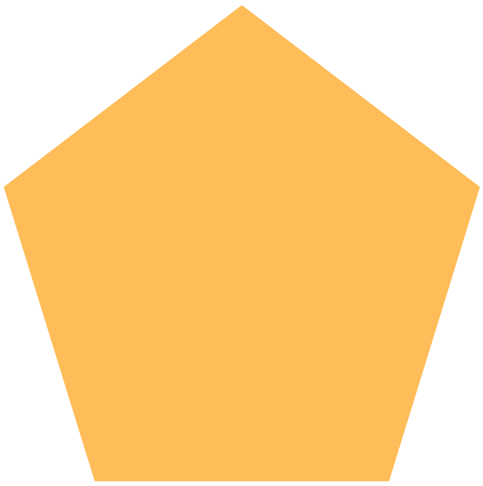
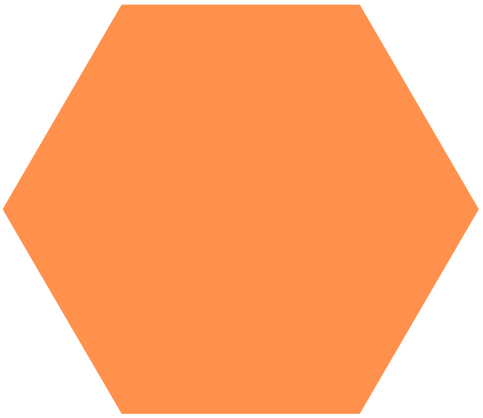

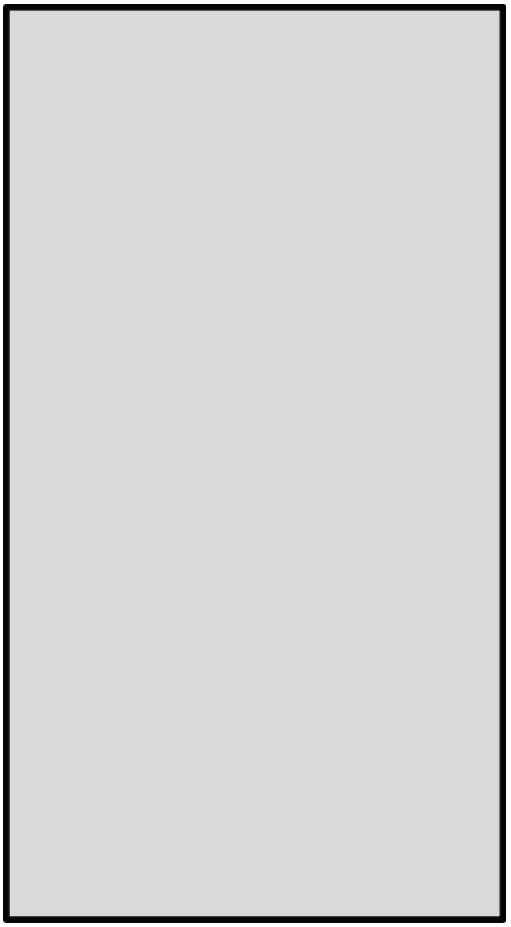

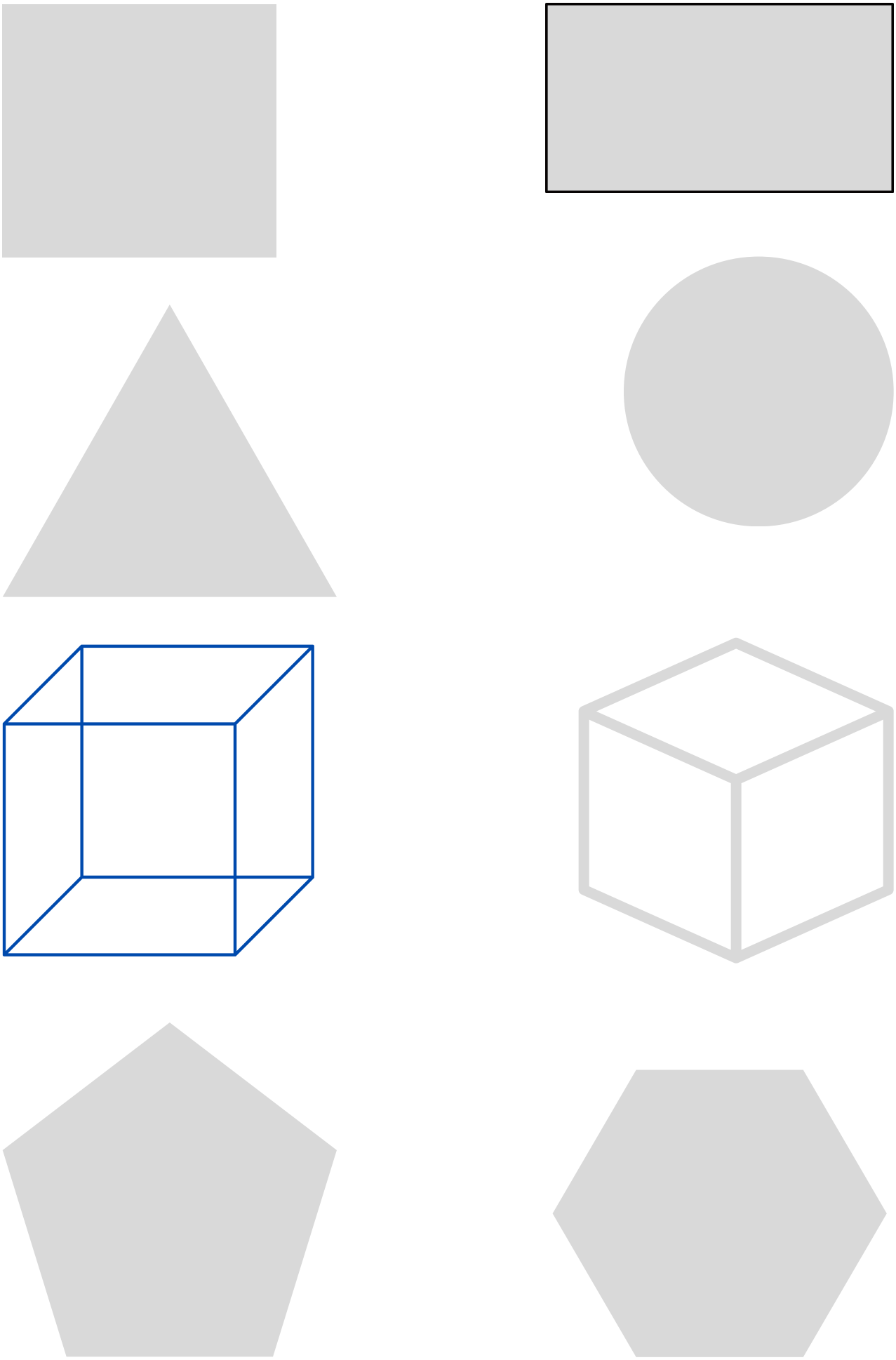

Pastatų nuotraukos dėlionėms - mokytoja iš anksto iškerpa į kelias dalis.

✂----------

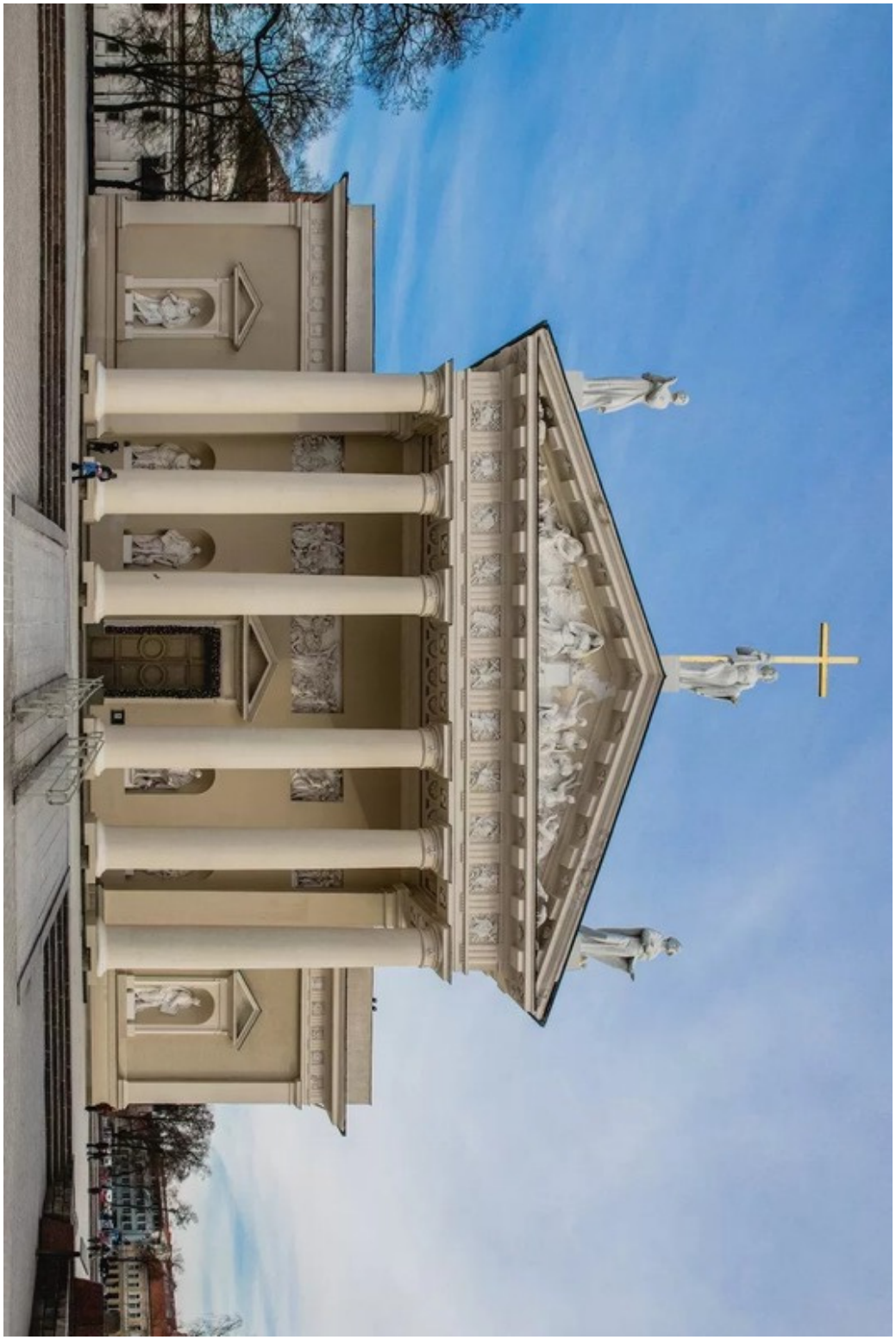

Vilniaus šv. vyskupo Stanislovo ir šv. Vladislovo arkikatedra bazilika. Šventaragio g.

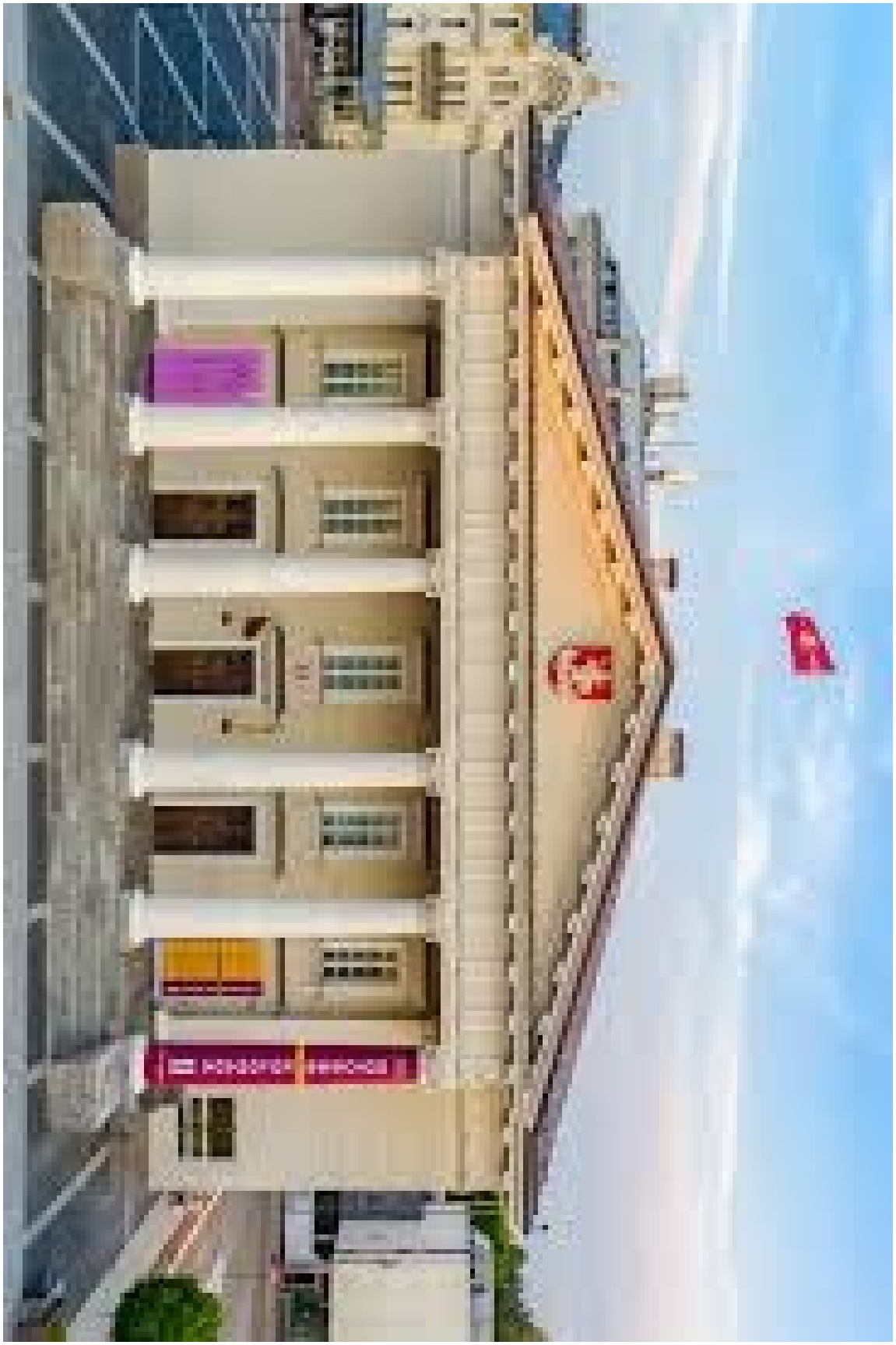

Vilniaus Rotušė, Didžioji g. 31

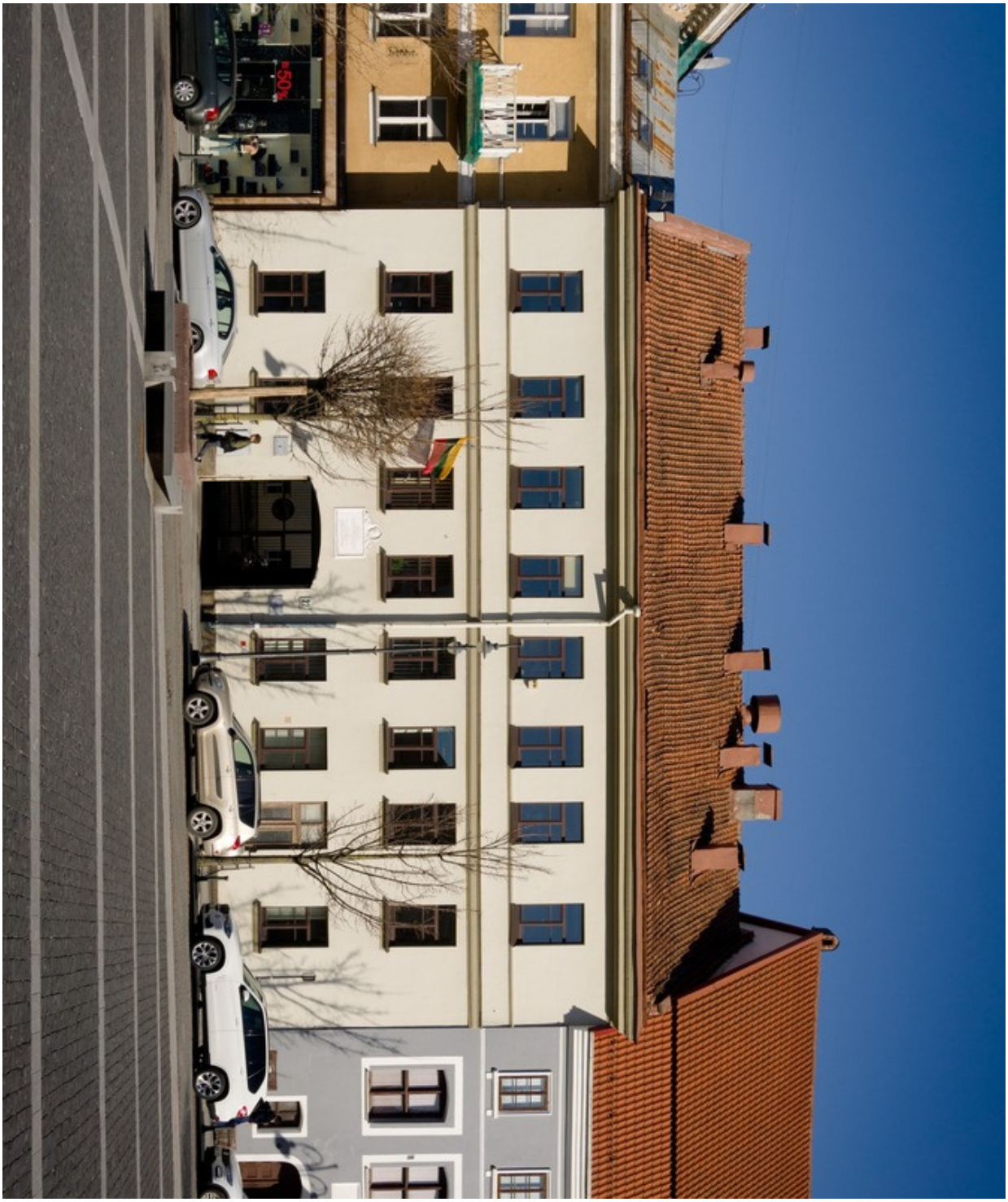

✂----------

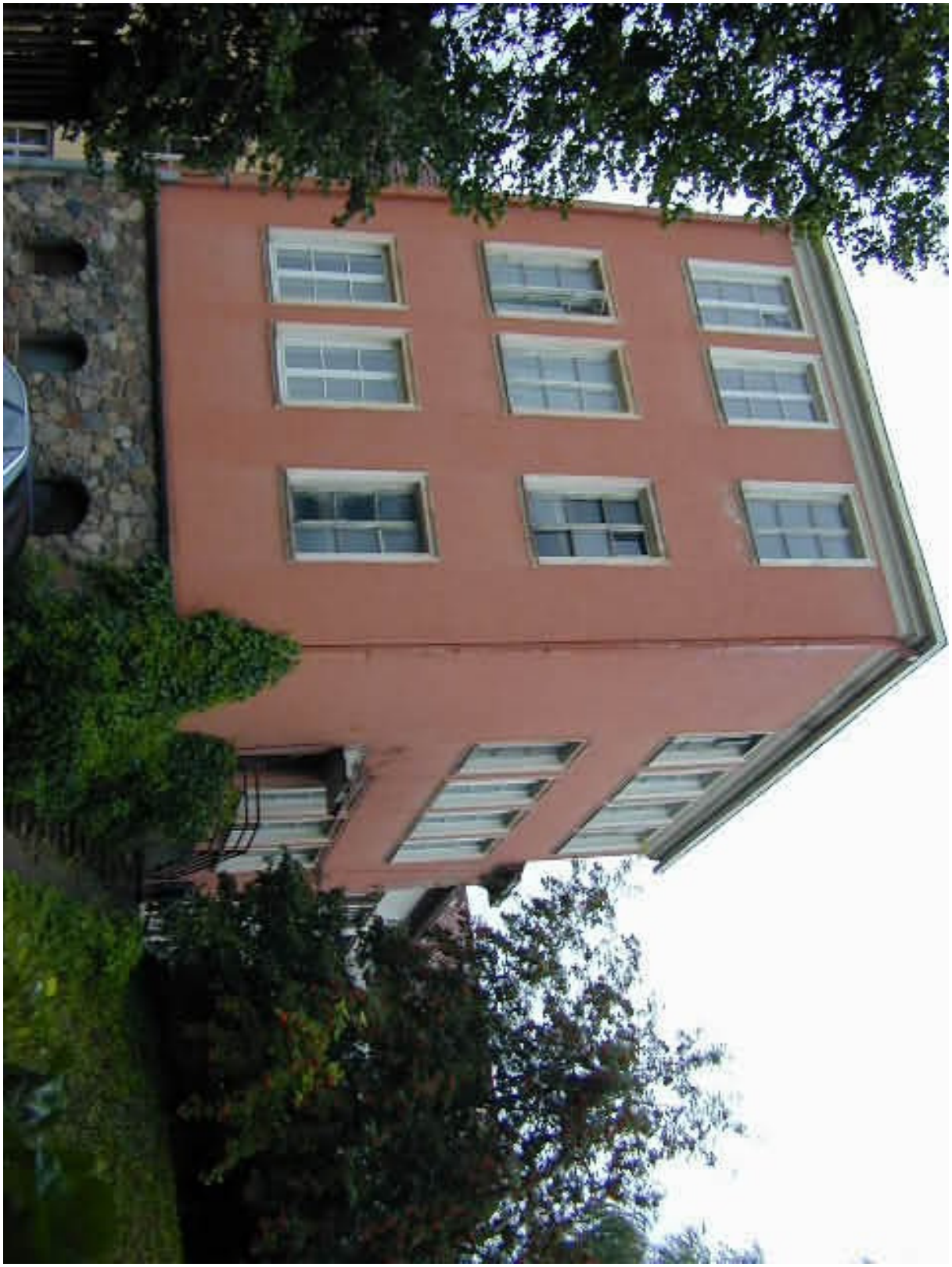

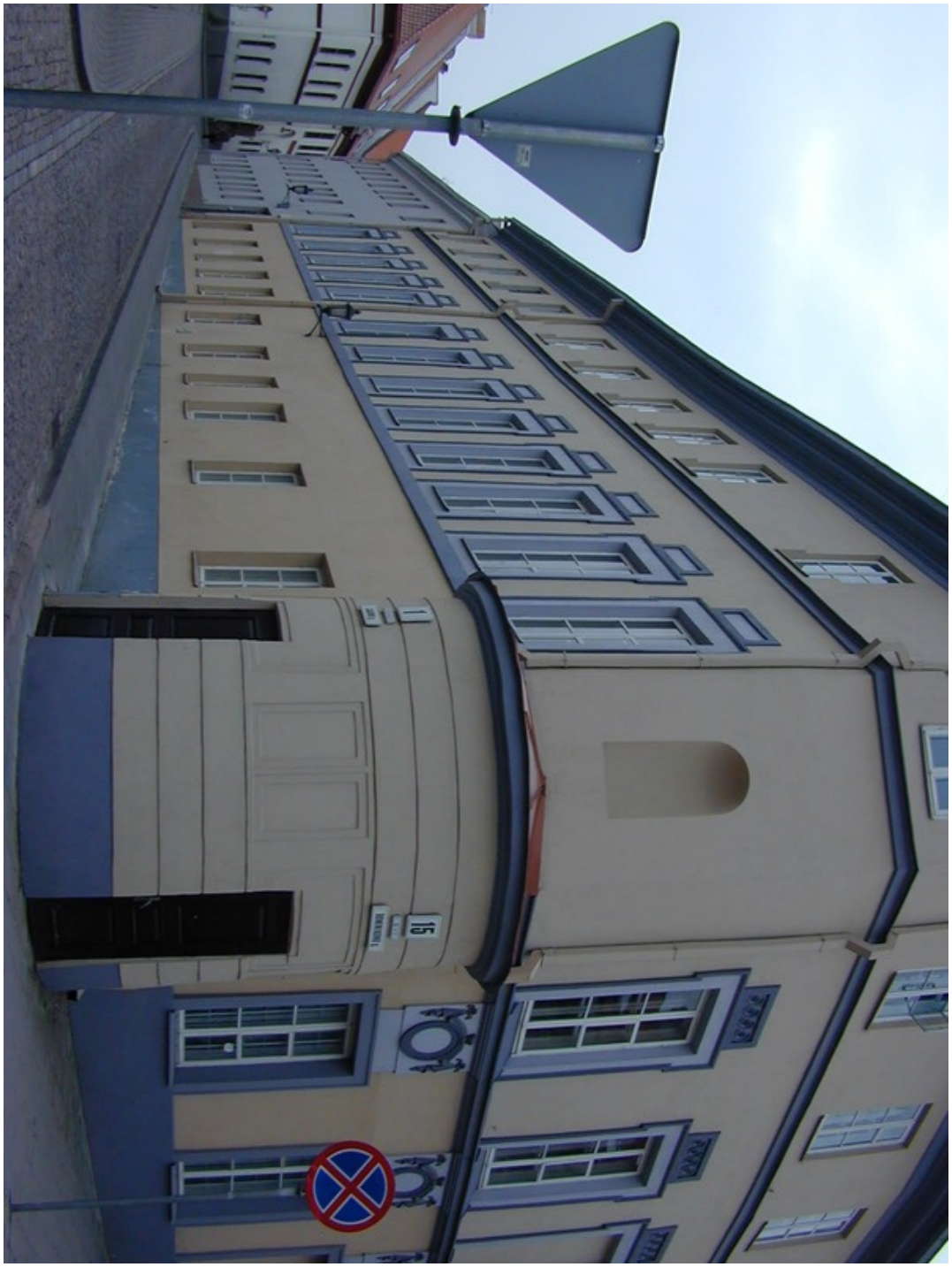

Dominikonų g 12, Vilnius
(gyvenamasis namas)

Dominikonų g. 15, Vilnius
mišrios paskirties pastartas (įsikūrusios įmonės, dalis gyvenama)

✂----------

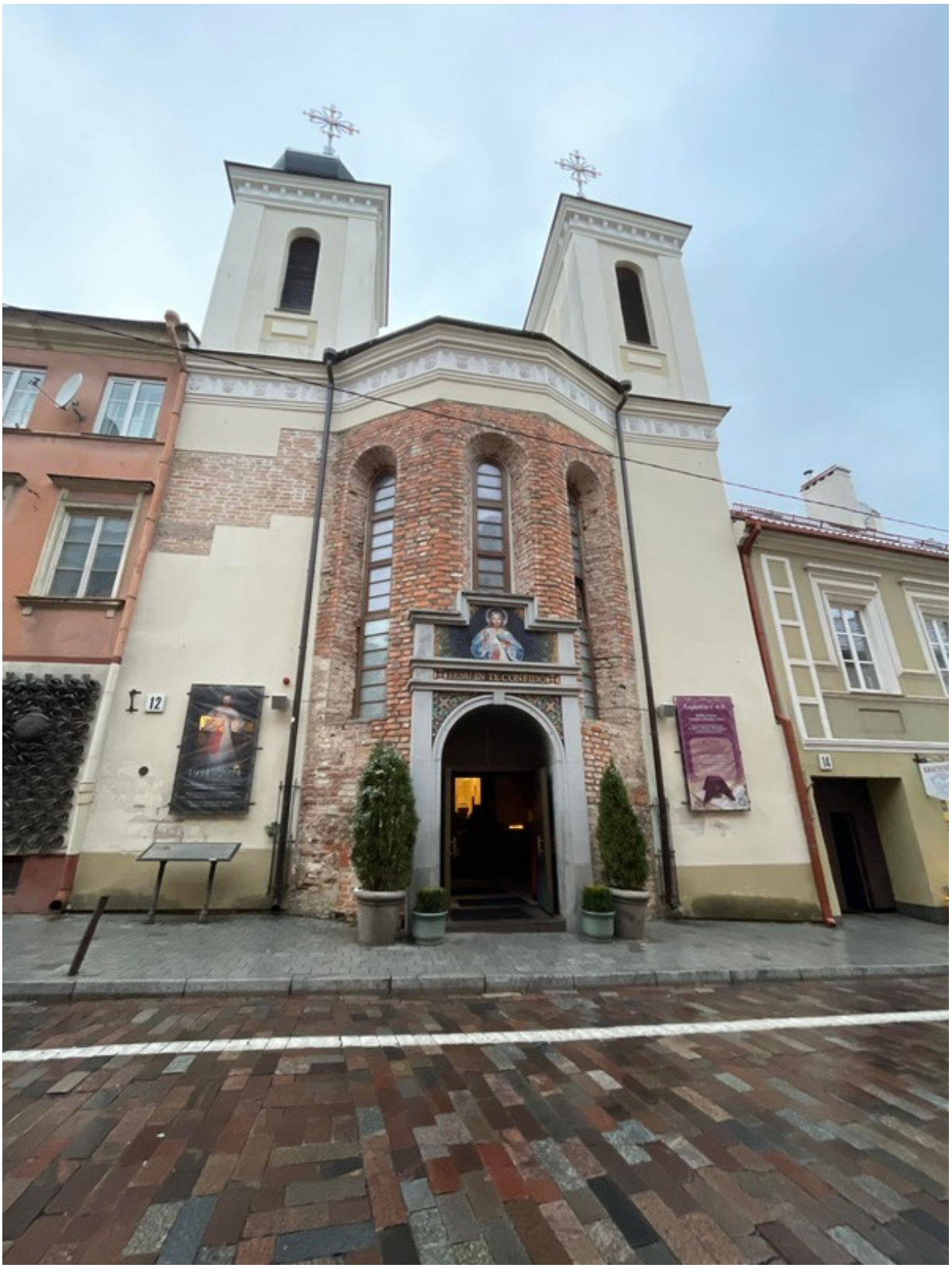

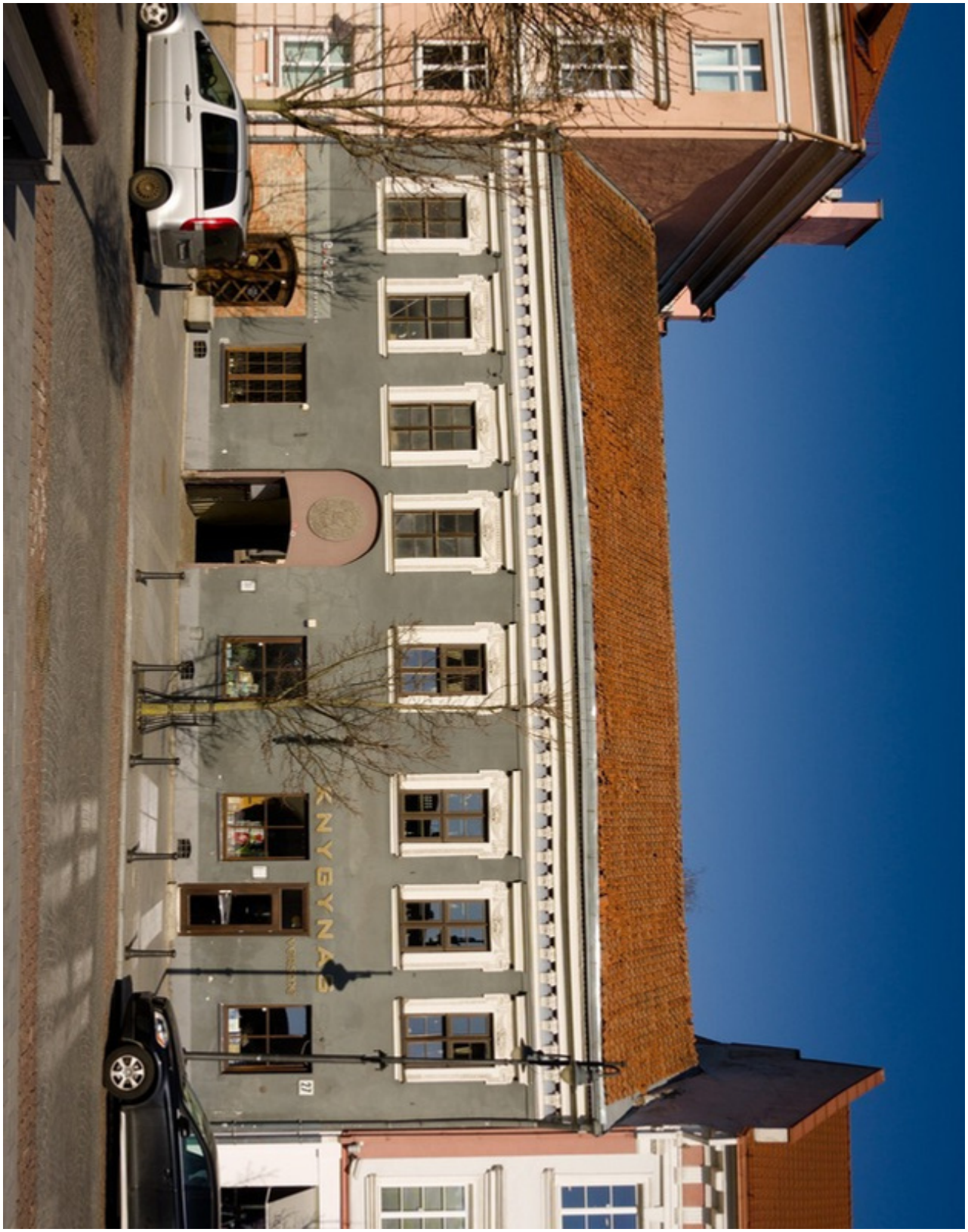

Vilniaus Dievo gailestingumo šventovė - bažnyčia.
Dominikonų g. 12, Vilnius

Knygynas. Vilnius. Didžioji g.27

✂----------

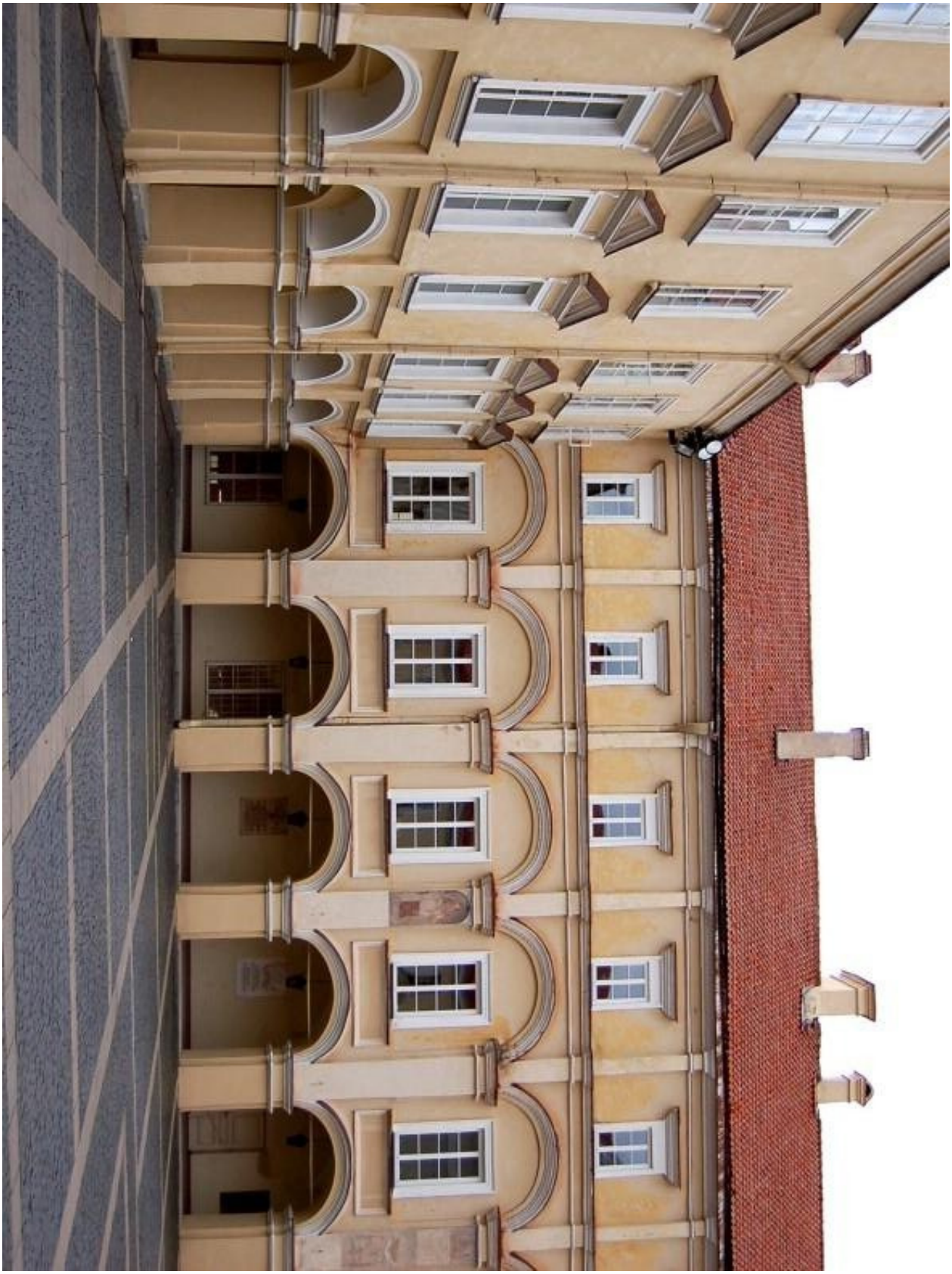

Vilniaus universitetas. Universiteto g.3

✂----------

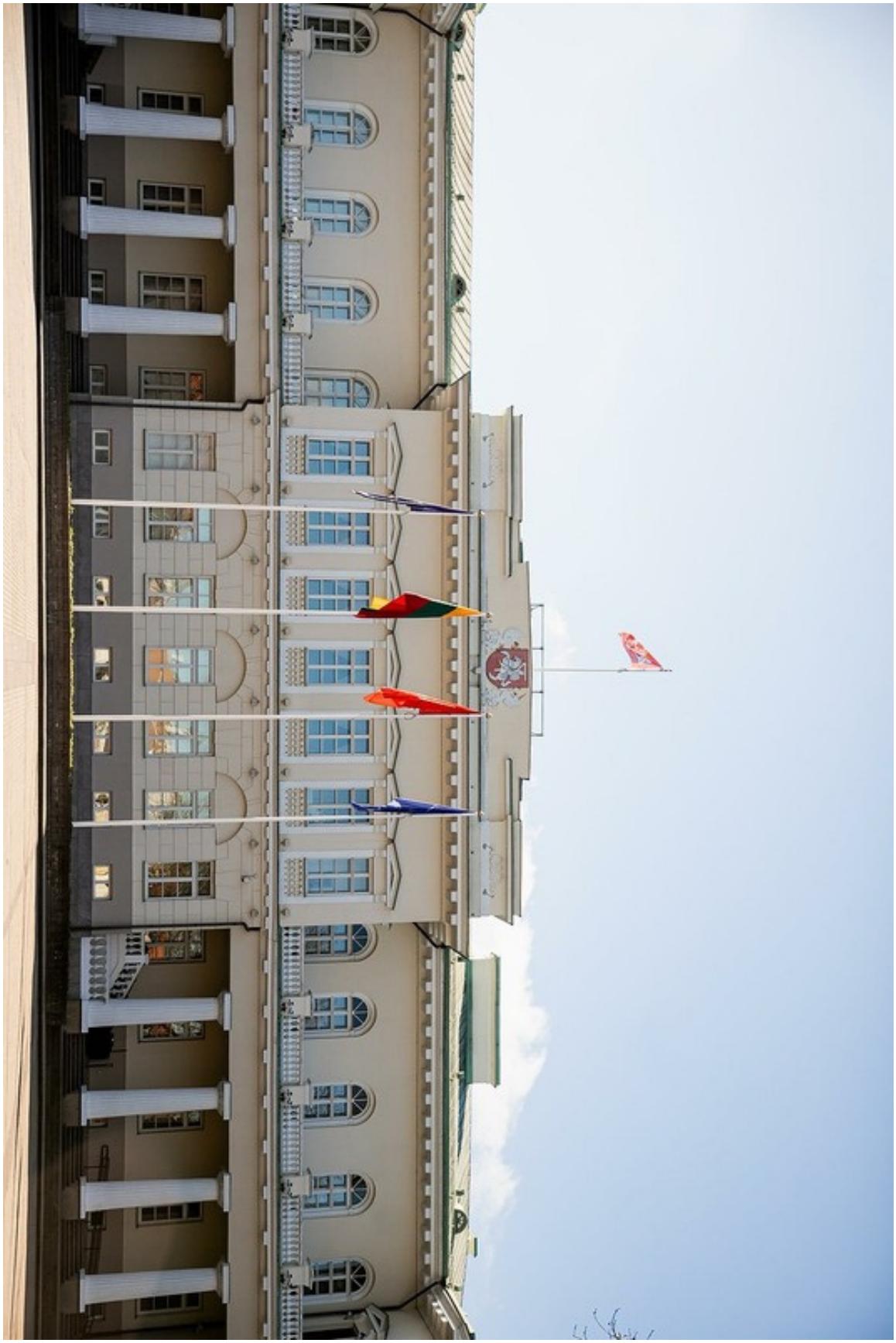

Didesnė delionė disleksiją turinčiam mokiniui. Iškirpti stambesnėmis dalimis

✂----------

Žodžių bankas:

ROTUŠĖ	KATEDRA
BAŽNYČIA	NAMAS
UNIVERSITETAS	MUZIEJUS
KNYGYNAS	STOGAS
PASTATAS	LANGAS

KVADRATAS	TRIKAMPIS
STAČIAKAMPIS	KUBAS
APSKRITIMAS	OVALAS

Galima papildyti žodžių banką.